Name: ..... Supervisor: .....

Class Teacher: .....

MA131 - Analysis 1
Workbook 4 Assignments

Due in 27th Oct

Assignment 1 Finish off the proof of Bernoulli's Inequality for $x > -1$ using *mathematical induction.* Note down where you use the fact that $x > -1$.

Assignment 2 Prove that if $x > 0$ then $(x^{1/n}) \to 1$.

Assignment 3 Use a calulator to explore the limit of $(2^n + 3^n)^{1/n}$. Now find the limit of the sequence $(x^n + y^n)^{1/n}$ when $0 \leq x \leq y$.

Assignment 4 Explore, with a calculator if necessary, and then write down a conjectured limit for the power sequence (x^n).

Assignment 5 Prove the first version of the Ratio Lemma by first using induction to show $a_n \leq l^n a_0$ and using the fact that (l^n) is a null sequence.

Assignment 6 Prove the second version of the Ratio Lemma by using its first version and then using the Shift Rule.

Assignment 7 State whether the following sequences tend to zero or infinity. Prove your answers:

1. $\frac{n^{1000}}{2^n}$
2. $\frac{1.0001^n}{n}$
3. $\frac{n!}{n^{1000}}$
4. $\frac{(n!)^2}{(2n)!}$

Assignment 8 Prove that $\left(\frac{x^n}{n!}\right) \to 0$ for all values of x.

Assignment 9 Prove that $\left(\frac{n!}{n^n}\right) \to 0$ as $n \to \infty$.

Assignment 10 Find the limit of the sequence $\left(\frac{x^n}{n^k}\right)$ as $n \to \infty$ for all values of $x > 0$ and $k = 1, 2, \ldots$

Assignment 11 Find the limits of the following sequences. Give reasons.

1. $\left(\frac{n^4 11^n + n^9 9^n}{7^{2n}+1}\right)$
2. $\left(\left(4^{10} + 2^n\right)^{1/n}\right)$
3. $\left(\frac{3n^3 + n\cos^2 n}{n^2 + \sin^2 n}\right)$
4. $\left(\left(3n^2 + n\right)^{1/n}\right)$

Assignment 12 Obtain a lower bound on $n!$.

Assignment 13 Use your upper and lower bounds on $n!$ to find the following limits: (i) $\left(\frac{n!2^n}{n^n}\right)$ (ii) $\left(\frac{n!4^n}{n^n}\right)$

Assignment 14 Show that $\lim p_n = 2\pi$.

Assignment 15 Consider the sequence of shapes in figure 5. Each is produced from the former by replacing each large step by two half-sized ones. Draw the "limiting" shape. Given that the original shape is a square of area 1, what is the perimeter and area of the n^{th}shape? Compare the limits of these sequences with the perimeter and area of the limiting shape.

Assignment 16 Consider the construction of the Koch curve, let p_n be its perimeter at the n^{th}stage and A_n be its area.

1. What is the number of sides of the shape at the n^{th}stage (for $n = 1$ the answer is 3).
2. Show that $p_{n+1} = \frac{4}{3}p_n$.
3. Prove that $(p_n) \to \infty$.
4. Show that, in making the $(n+1)^{\text{th}}$ shape, each little triangle being added has area $\frac{1}{9^n}A_1$.
5. Show that $A_{n+1} = A_n + \frac{3}{9}\left(\frac{4}{9}\right)^{n-1} A_1$.
6. Prove that $(A_n) \to \frac{8}{5}A_1$.